Name:

Date:

total marks

Procedural Measure the Length of a Line Sample Year 2

1.

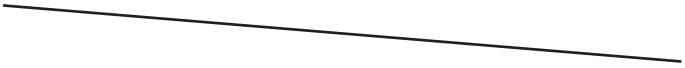

Use a ruler to measure the length of this line.

centimetres

2.

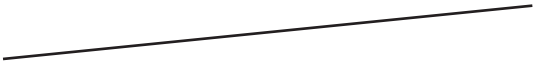

Use a ruler to measure the length of this line.

centimetres

3.

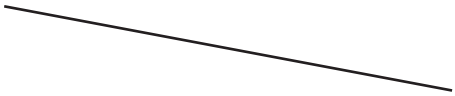

Use a ruler to measure the length of this line.

centimetres

4.

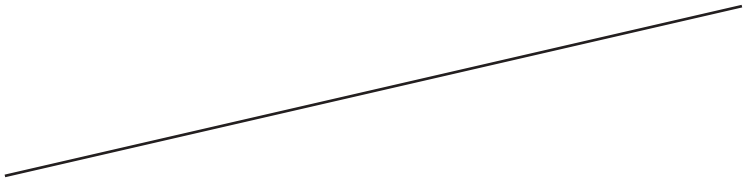

Use a ruler to measure the length of this line.

centimetres

5.

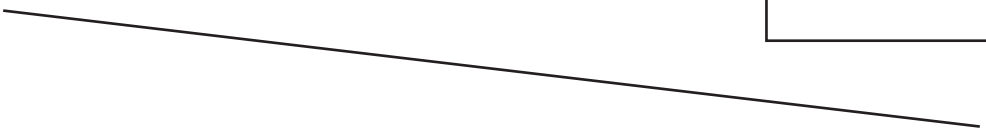

Use a ruler to measure the length of this line.

centimetres

1. 9 centimetres. Accept 8.8cm to 9.2cm.
2. 7 centimetres. Accept 6.8cm to 7.2cm.
3. 6 centimetres. Accept 5.8cm to 6.2cm.
4. 10 centimetres. Accept 9.8cm to 10.2cm.
5. 13 centimetres. Accept 12.8cm to 13.2cm.