How much money is in my jar?

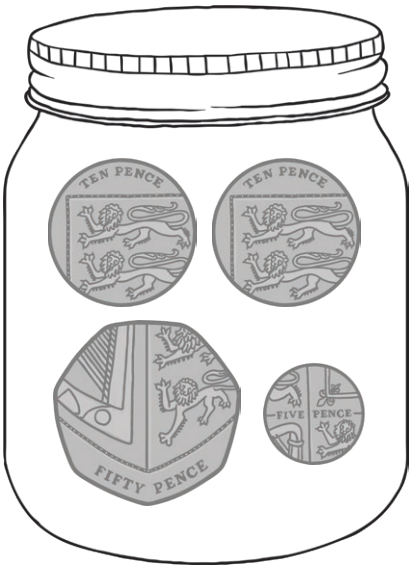

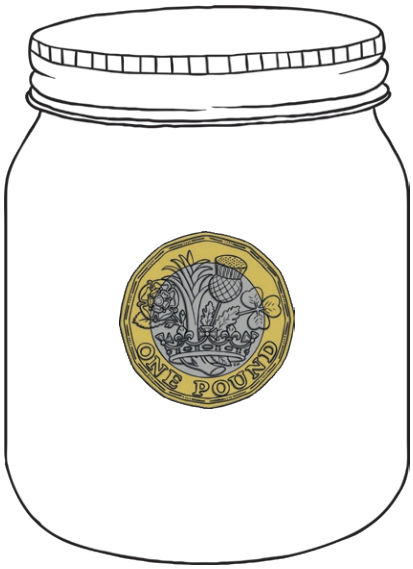

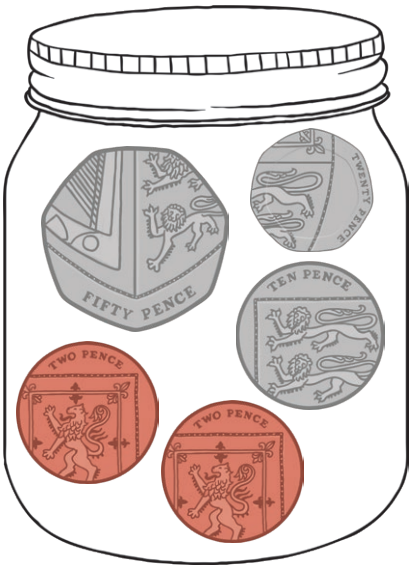

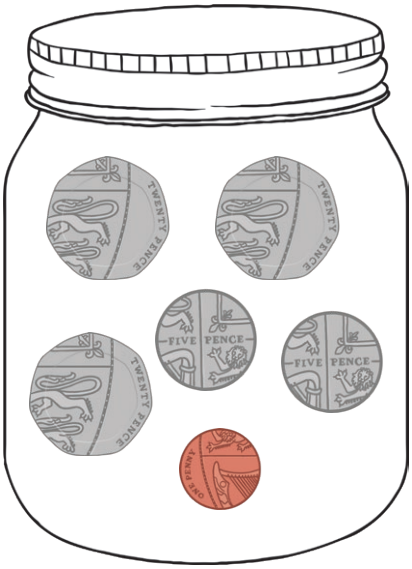

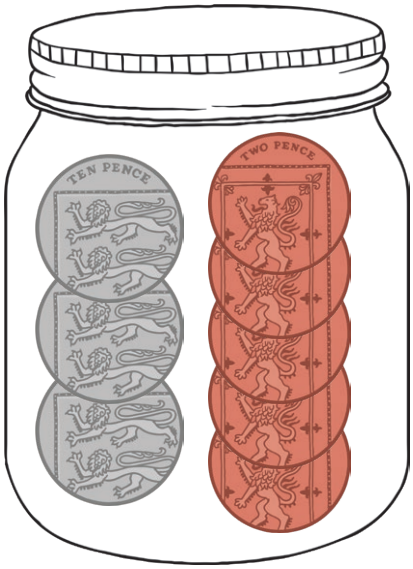

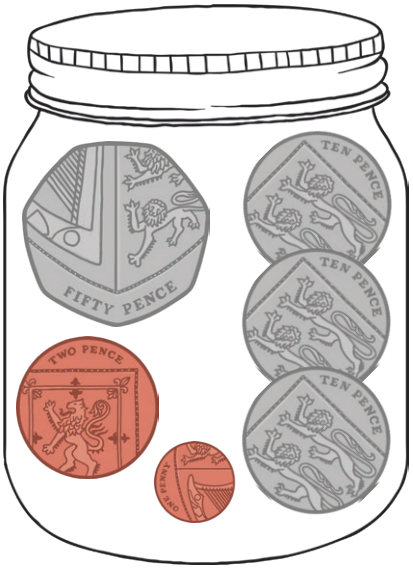

Make the following totals in the money jars by cutting out the coins on the next page.

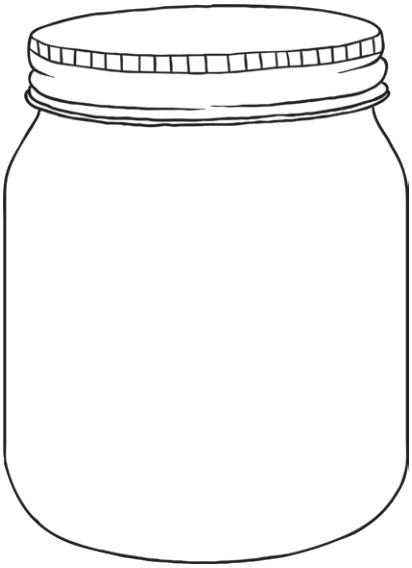

36p

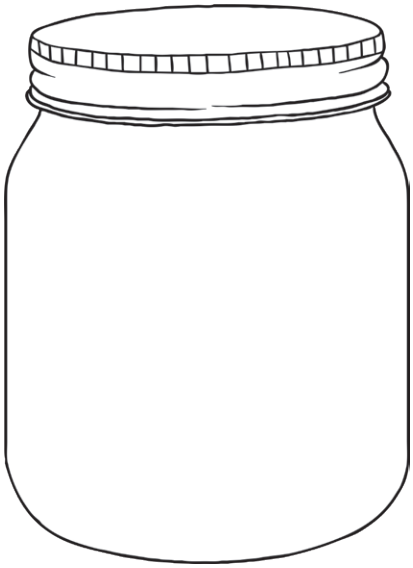

91p

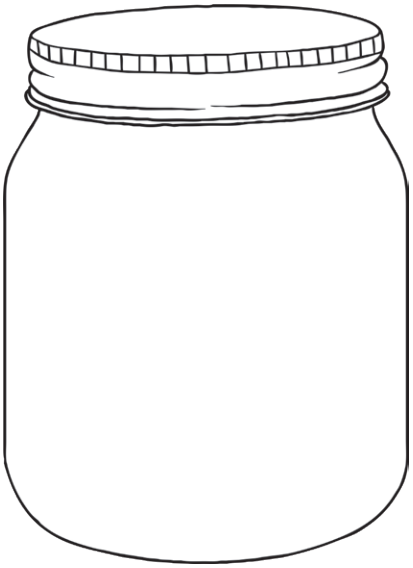

59p

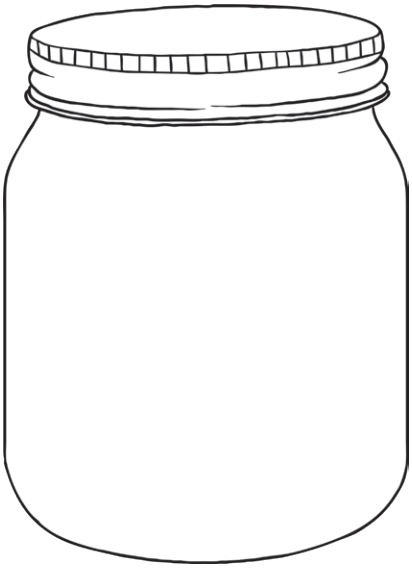

43p

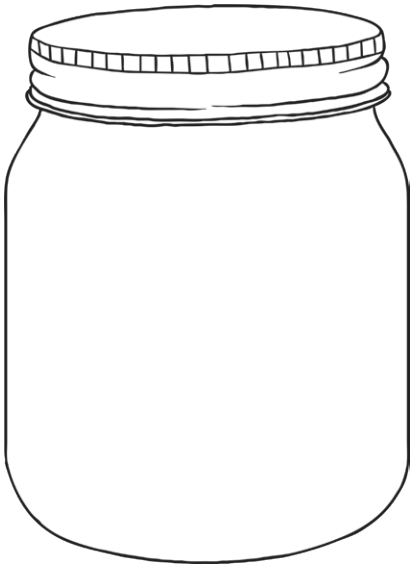

62p

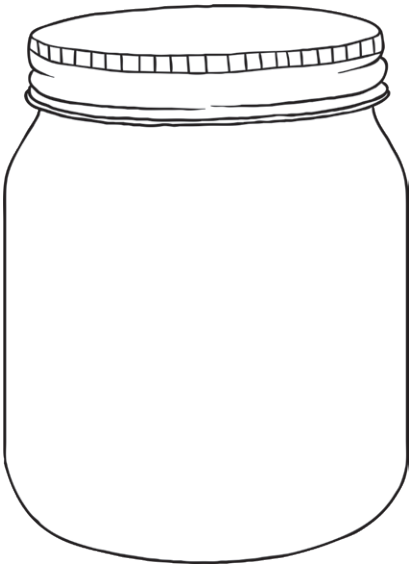

88p

How much money is in my jar? **Answers**

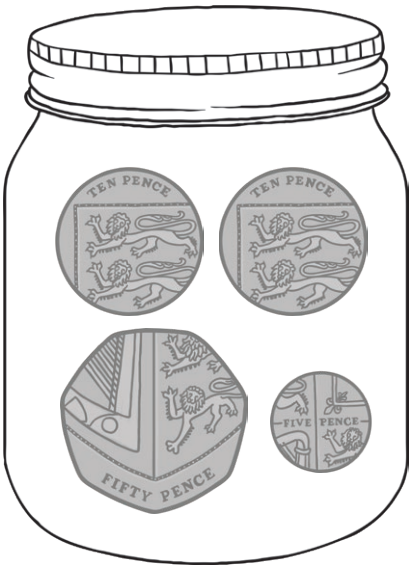

75p

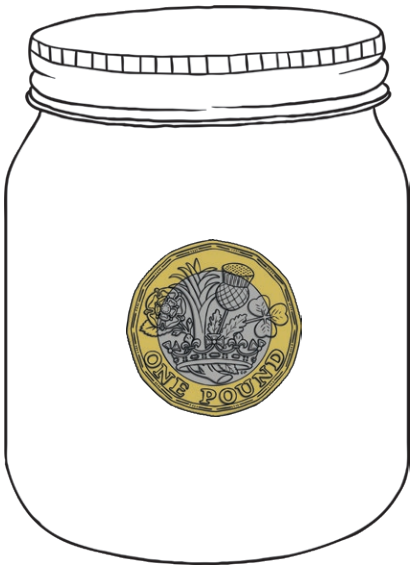

£1

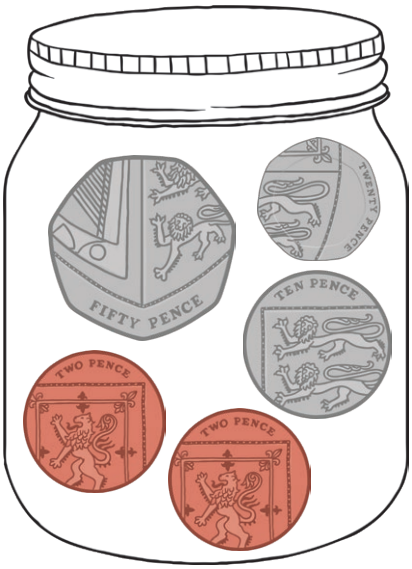

84p

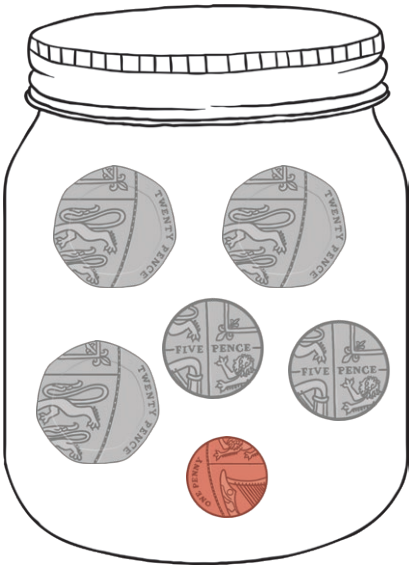

71p

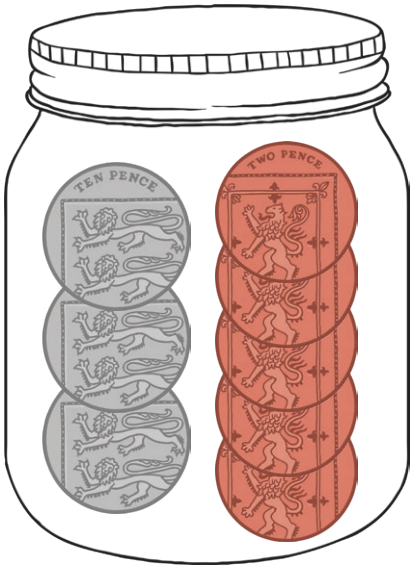

42p

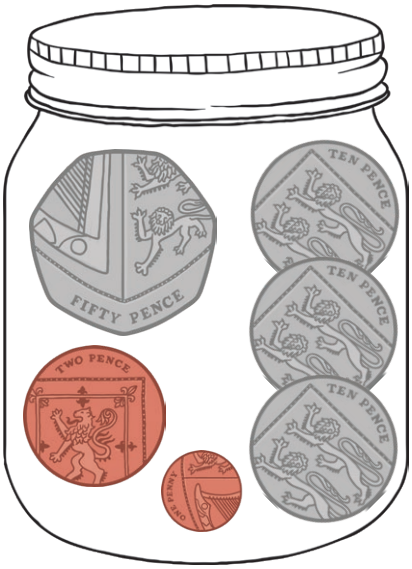

83p

How much money is in my jar?

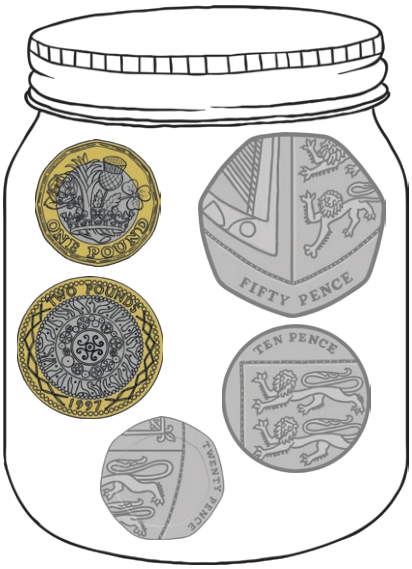

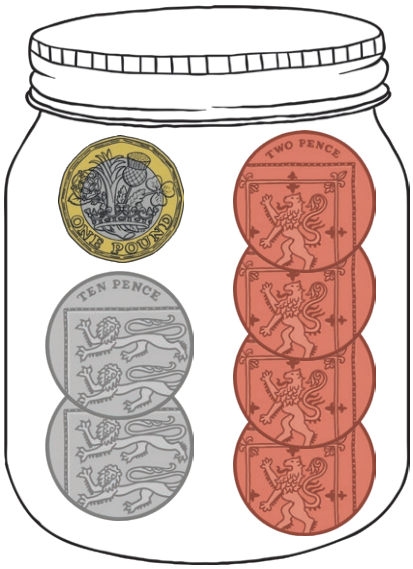

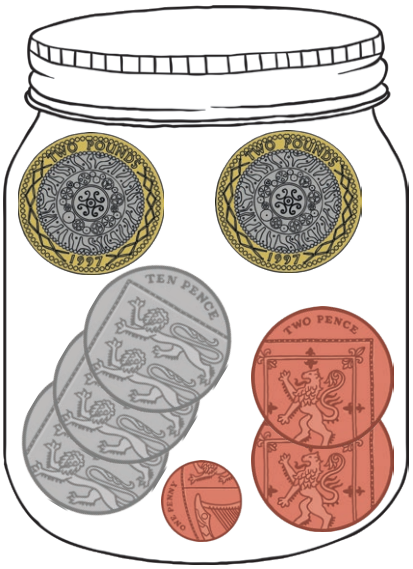

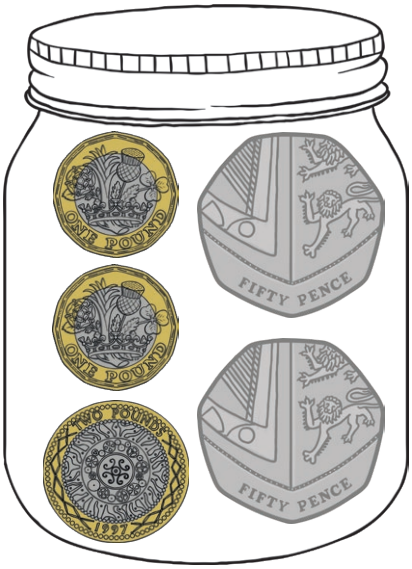

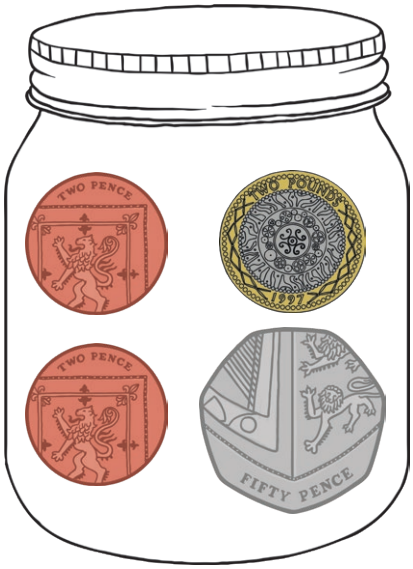

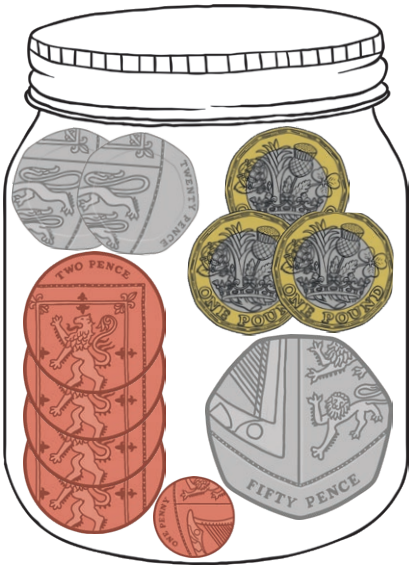

visit twinkl.com

Make the following totals in the money jars by cutting out the coins on the next page.

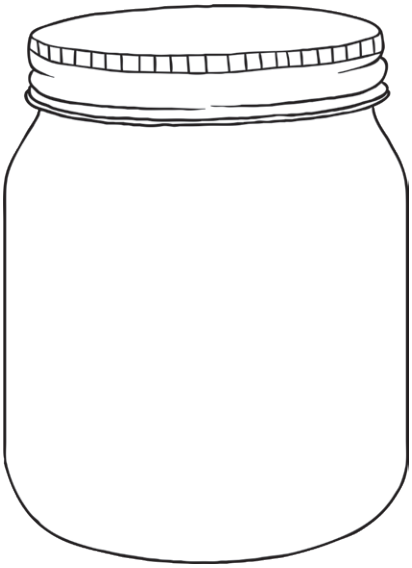

£2.65

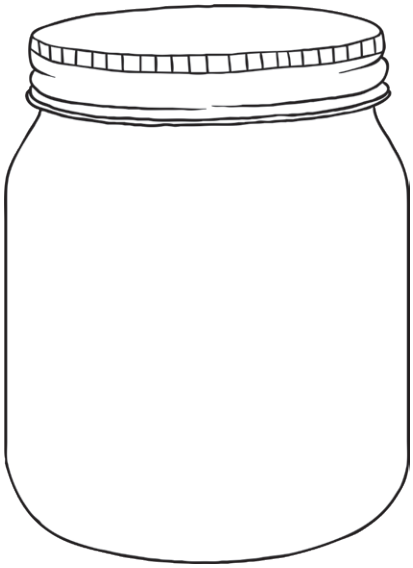

£1.98

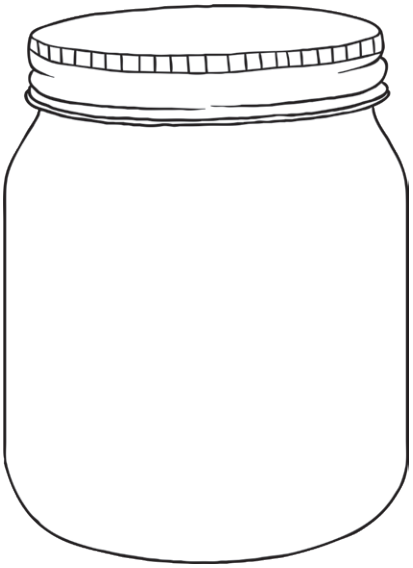

£4.20

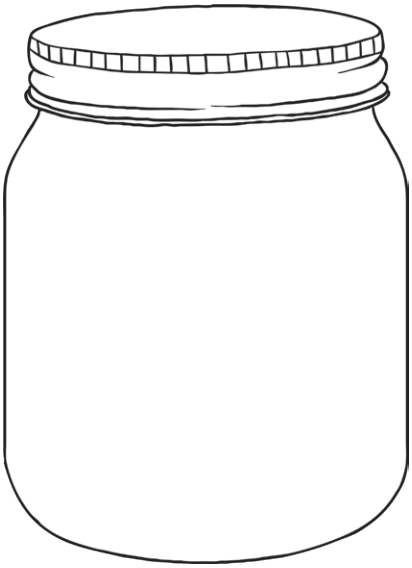

£1.42

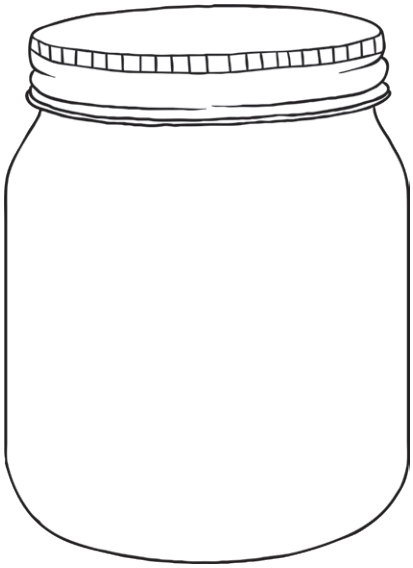

£3.75

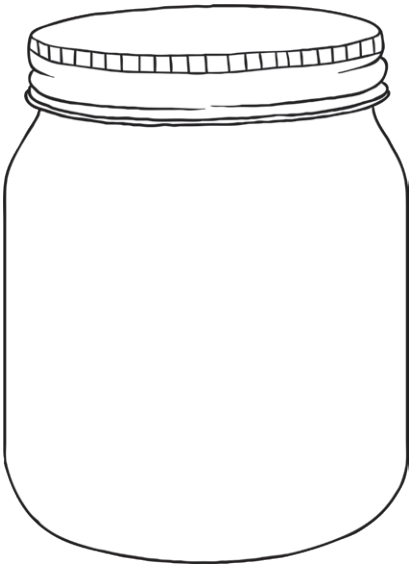

£2.72

How much money is in my jar? **Answers**

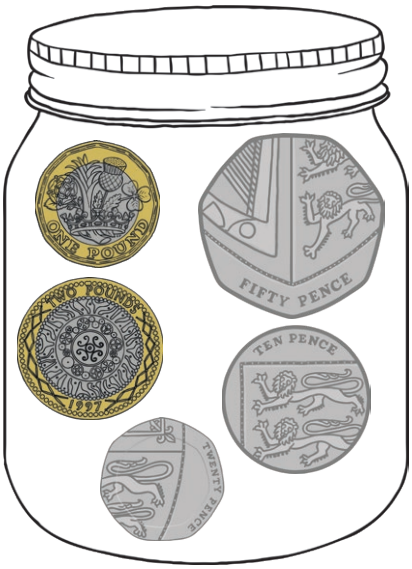

£3.80

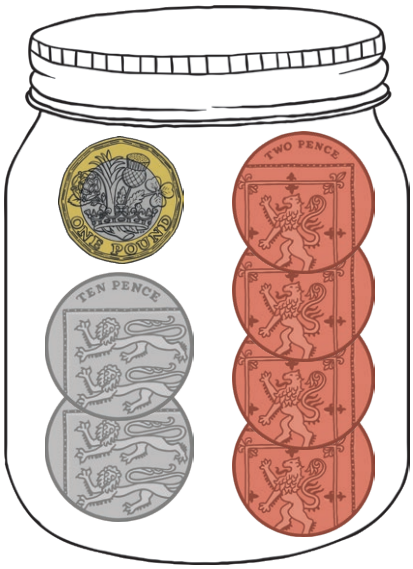

£1.28

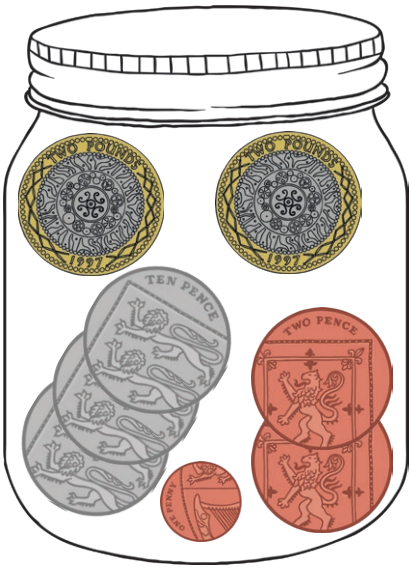

£4.35

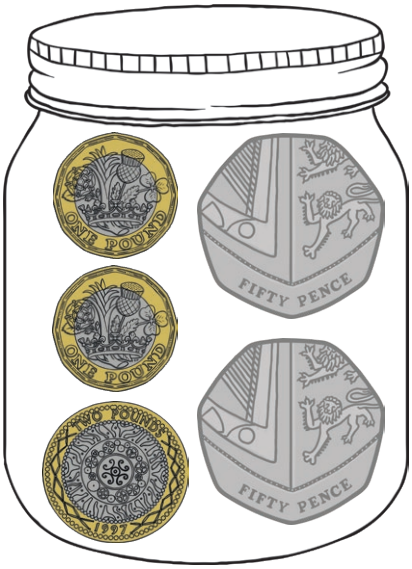

£5.00

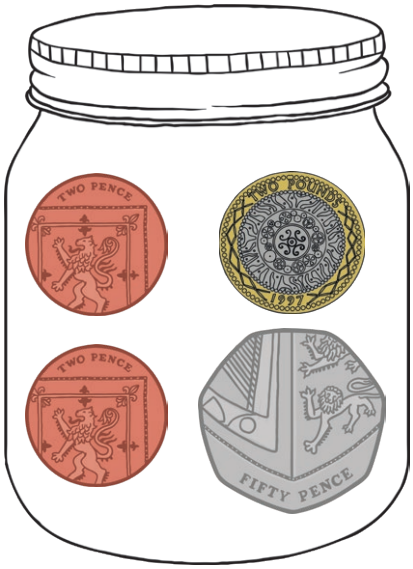

£2.54

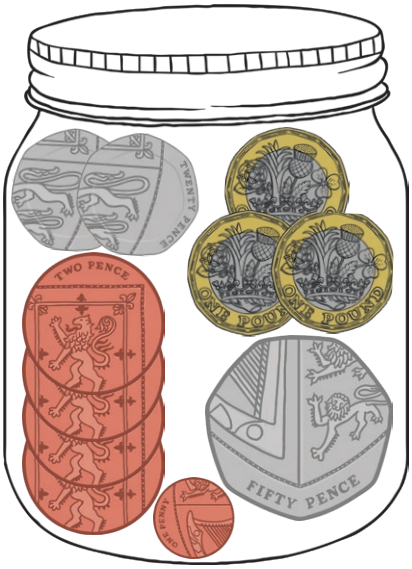

£3.99

How much money is in my jar?

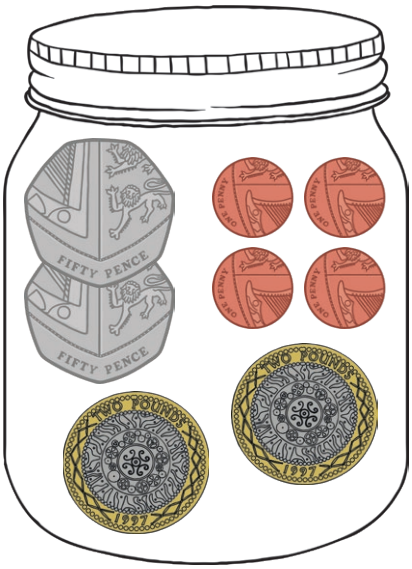

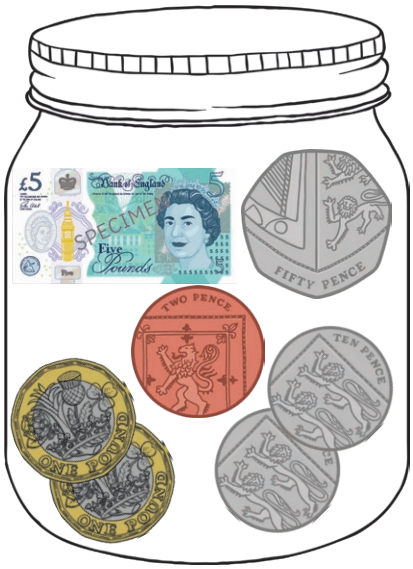

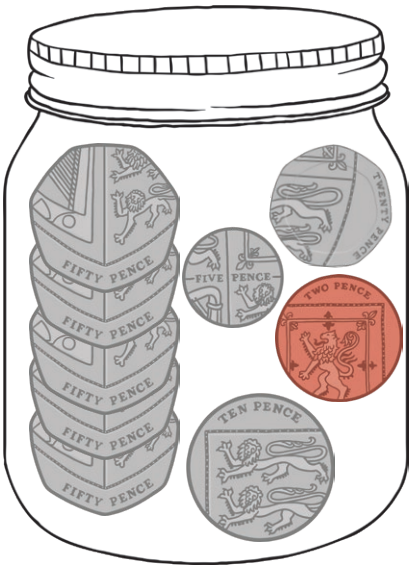

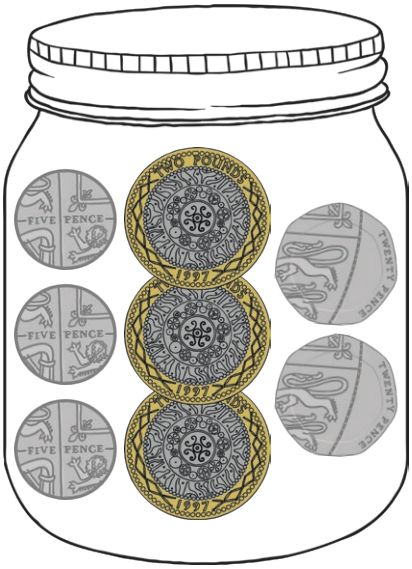

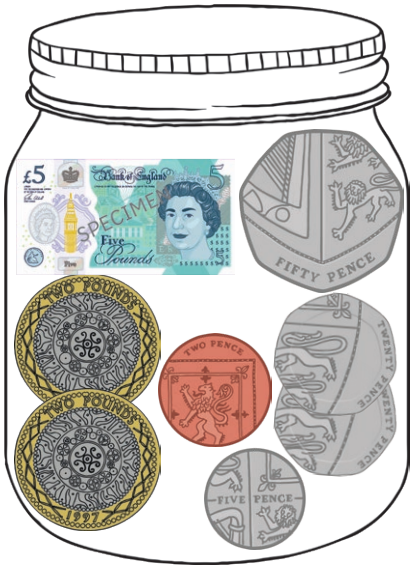

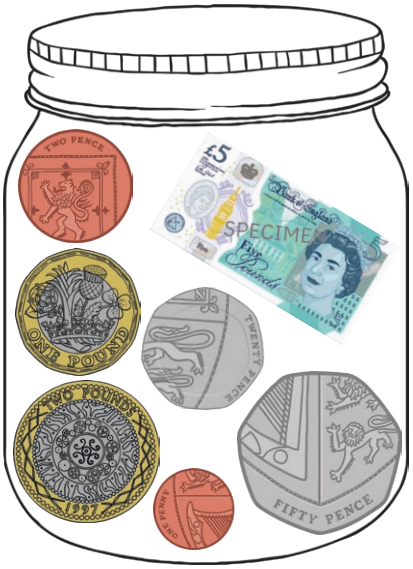

Make the following totals in the money jars by cutting out the coins on the next page.

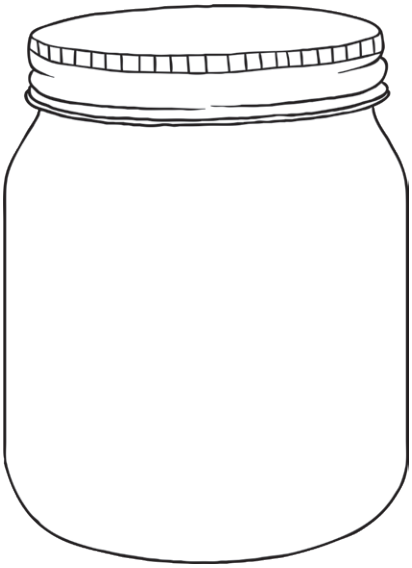

£4.85

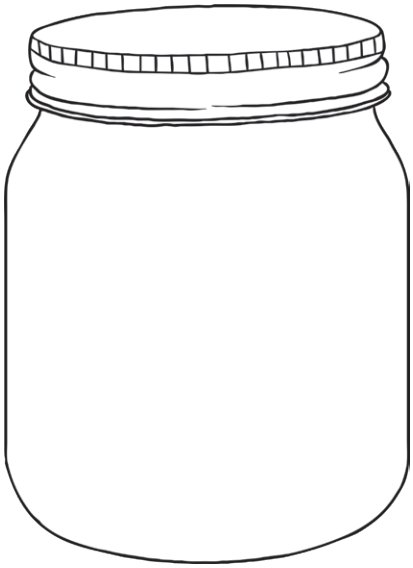

£6.78

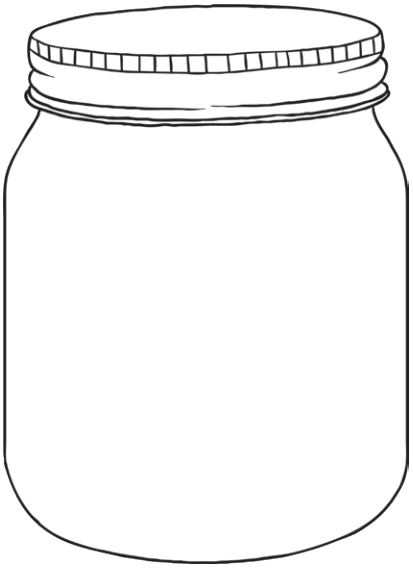

£8.28

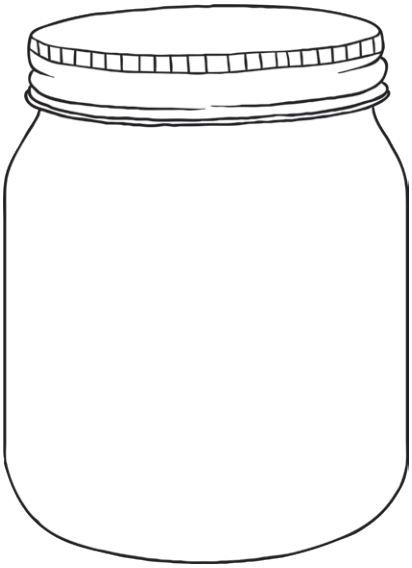

£7.40

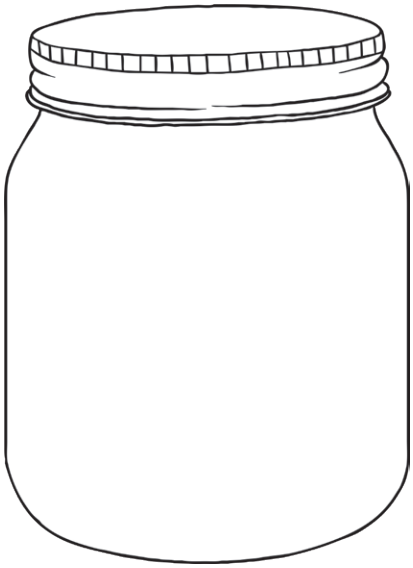

£9.06

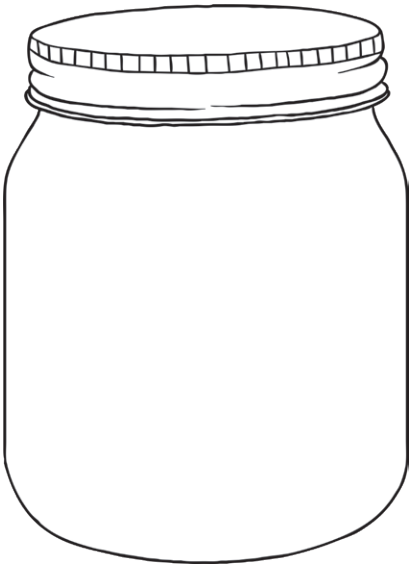

£5.94

How much money is in my jar? **Answers**

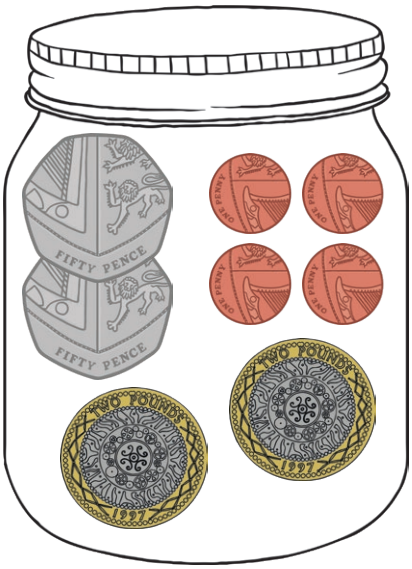

£5.04

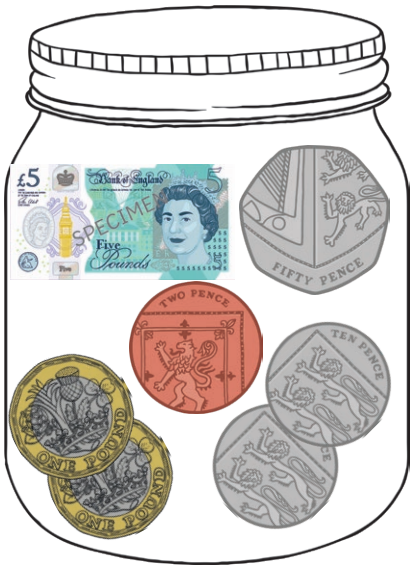

£7.72

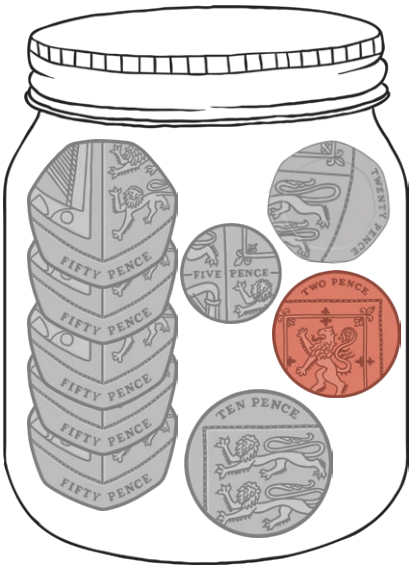

£2.87

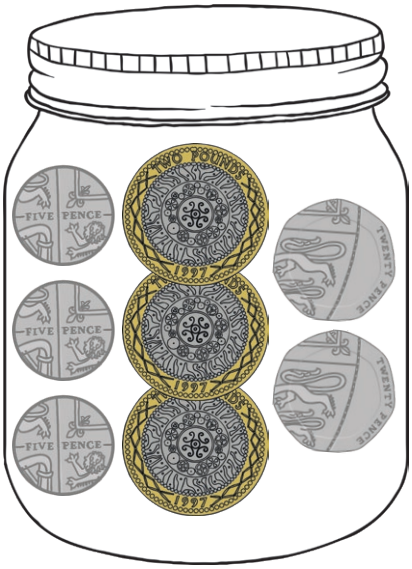

£6.55

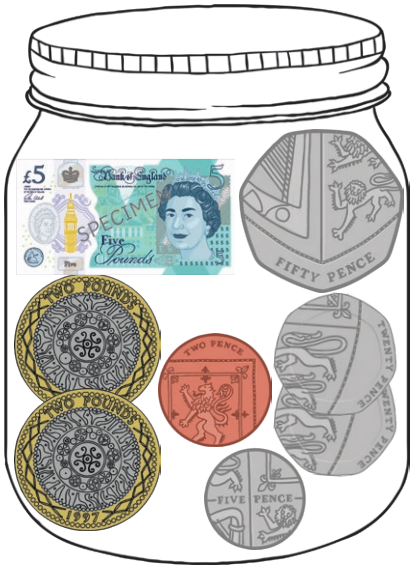

£9.99

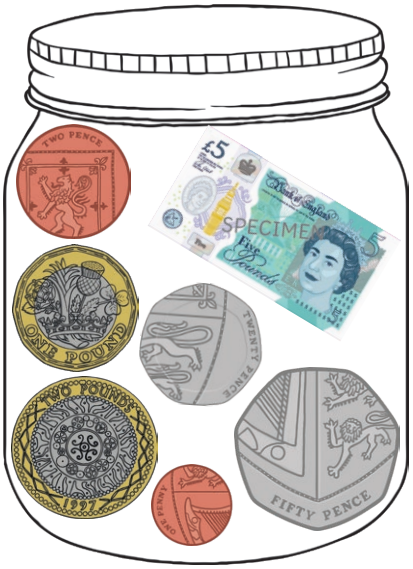

£8.73

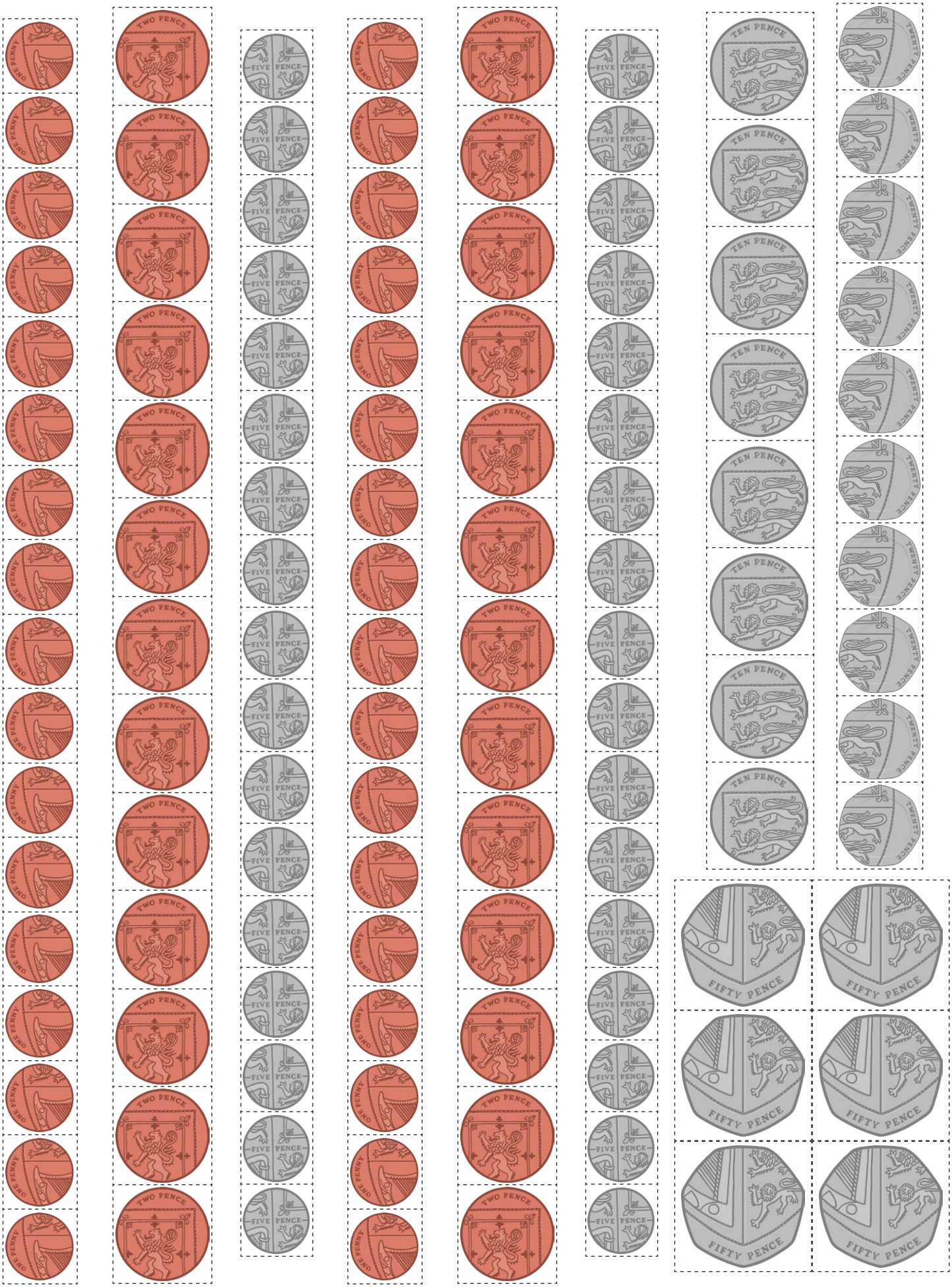

visit twinkl.com

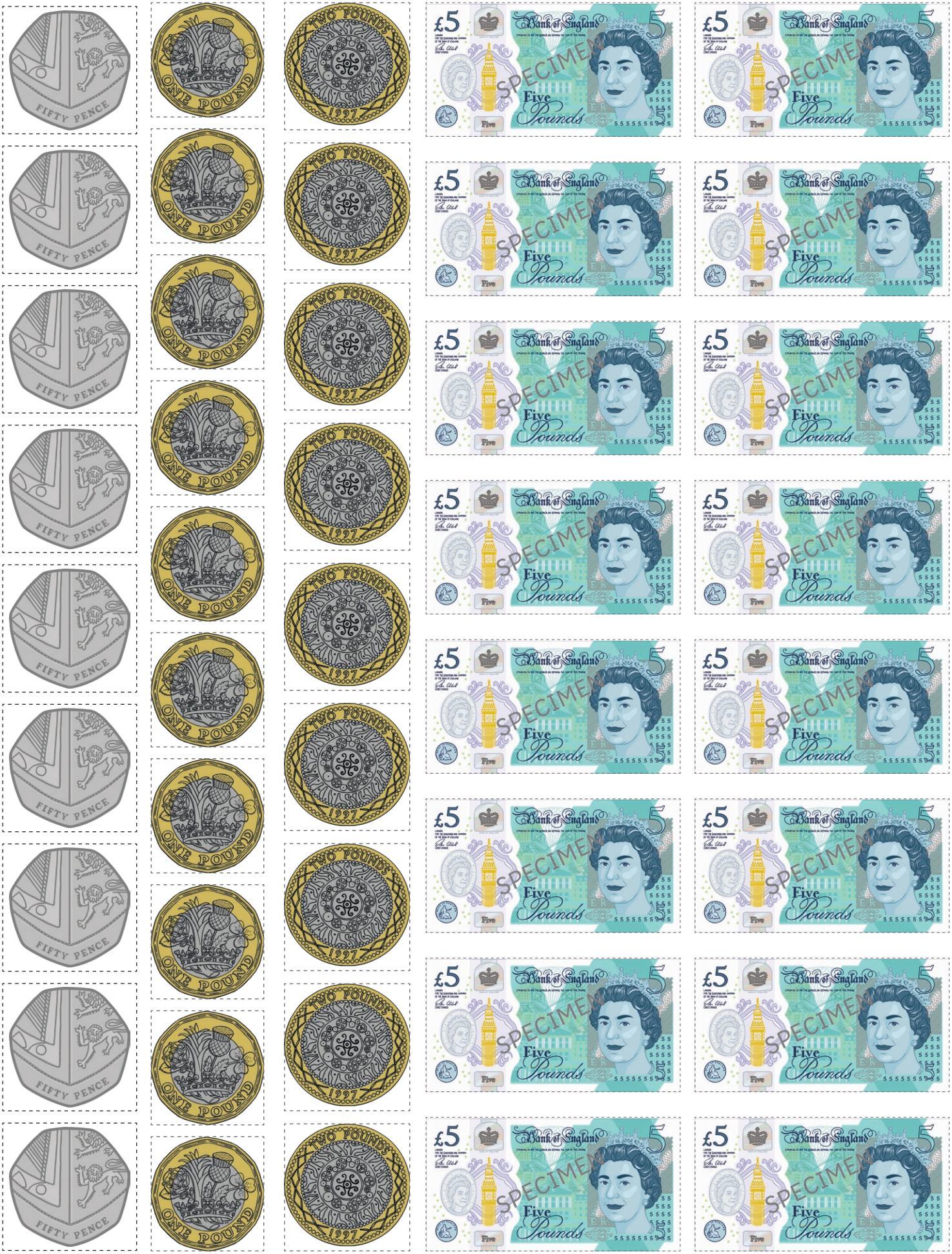

twinkl
visit twinkl.com
twinkl Quality Standard Approved