Comparing Digestive Systems

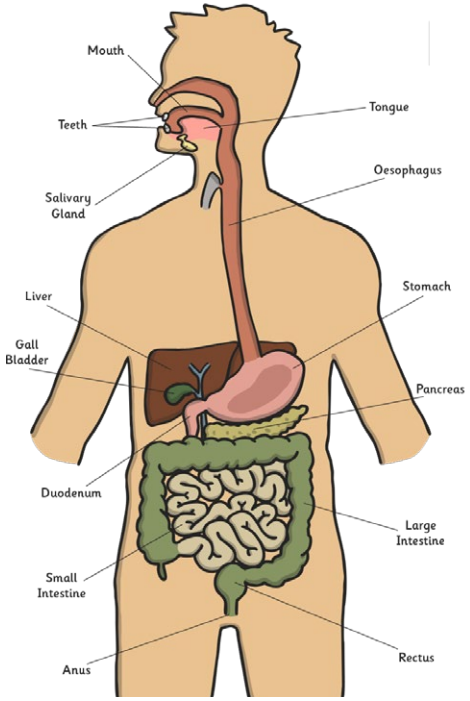

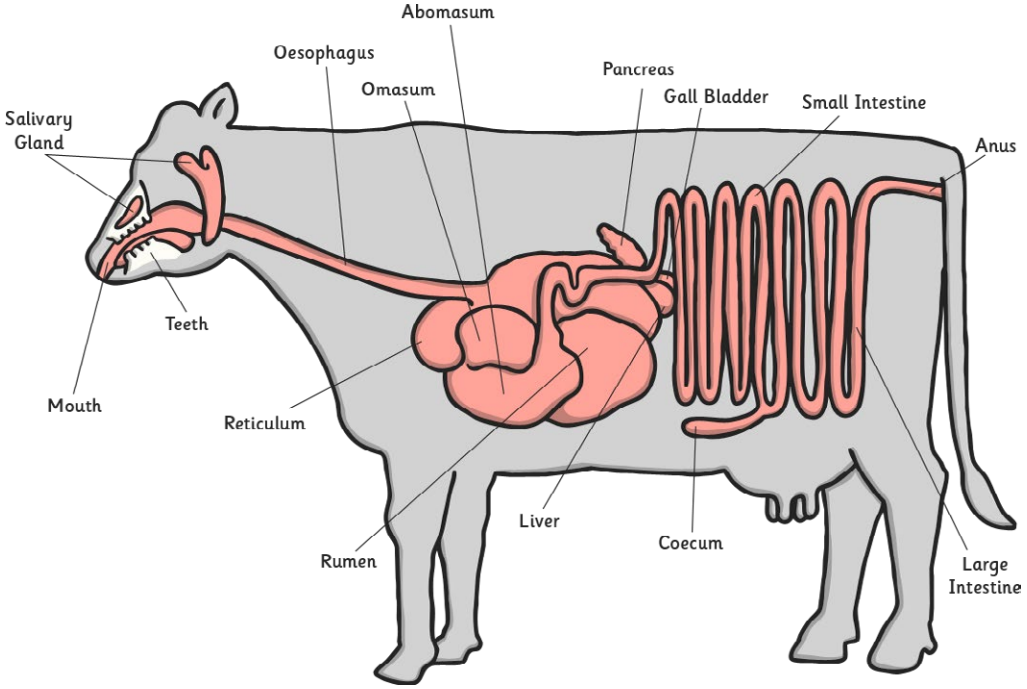

Complete the following table:

Note: The Omasum, Abomasum, Reticulum and Rumen are the names of the cow's stomachs.

Similar Parts of the Digestive System	Different Parts of the Digestive System

Comparing Digestive Systems

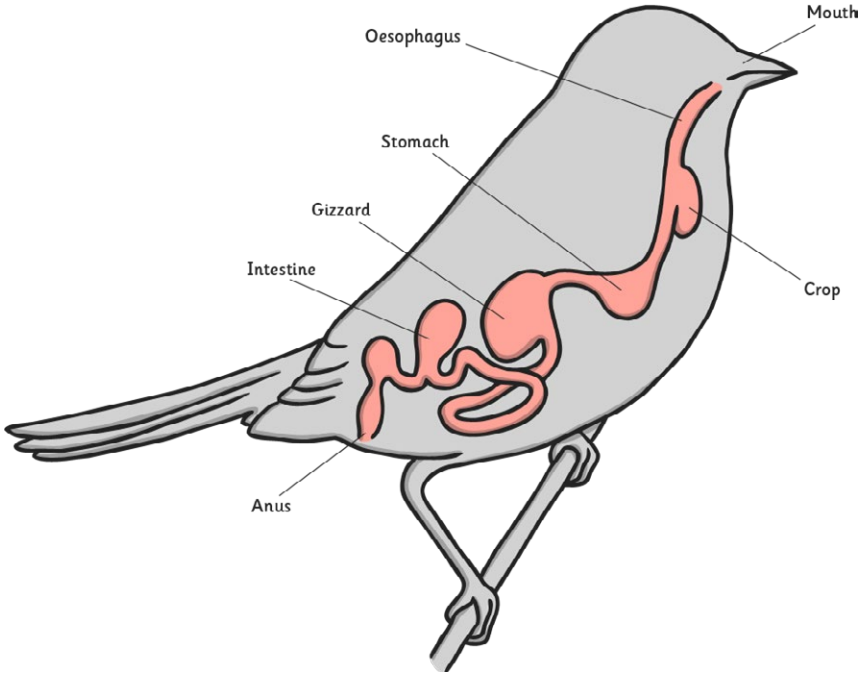

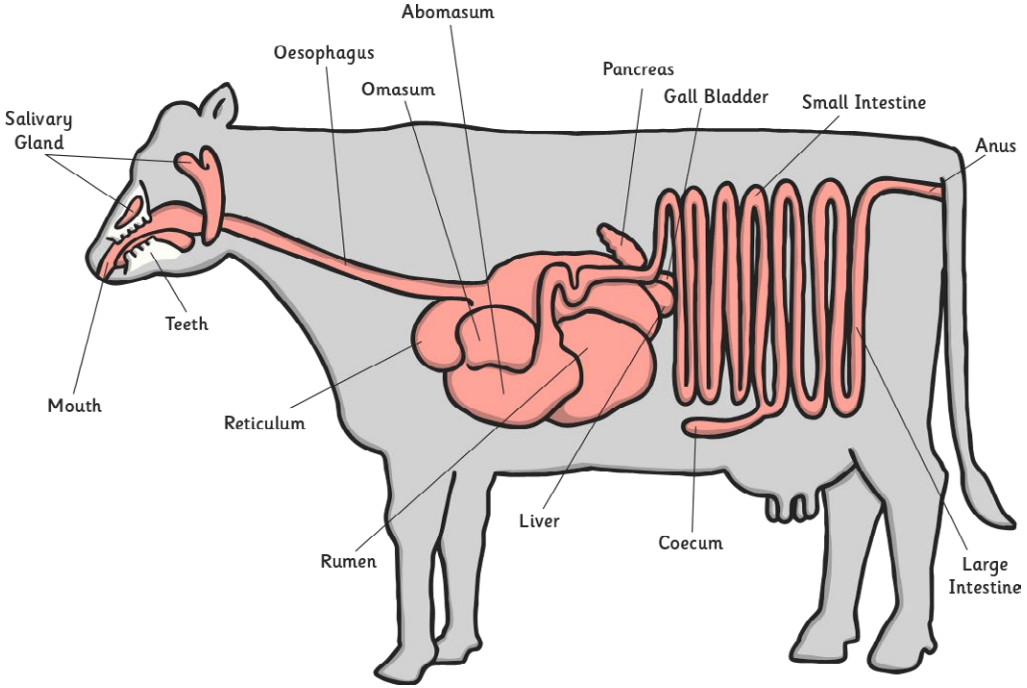

Complete the following table:

Note: The Omasum, Abomasum, Reticulum and Rumen are the names of the cow's stomachs.

Similar Parts of the Digestive System	Different Parts of the Digestive System

Comparing Digestive Systems

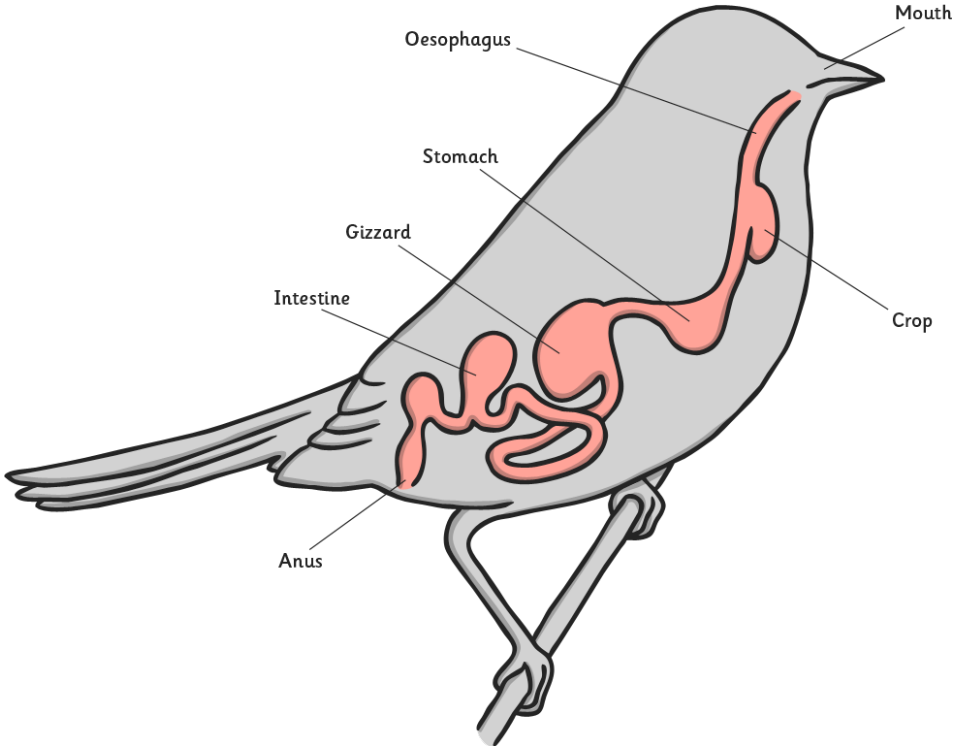

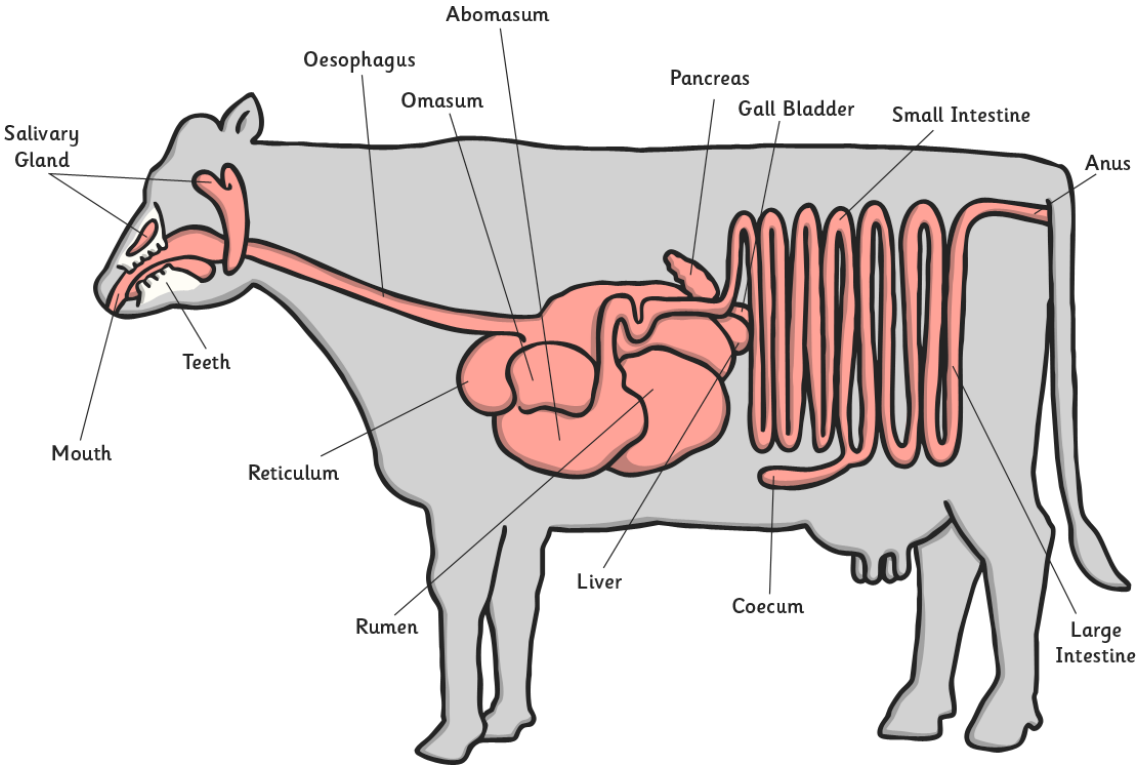

Note: The Omasum, Abomasum, Reticulum and Rumen are the names of the cow's stomachs.

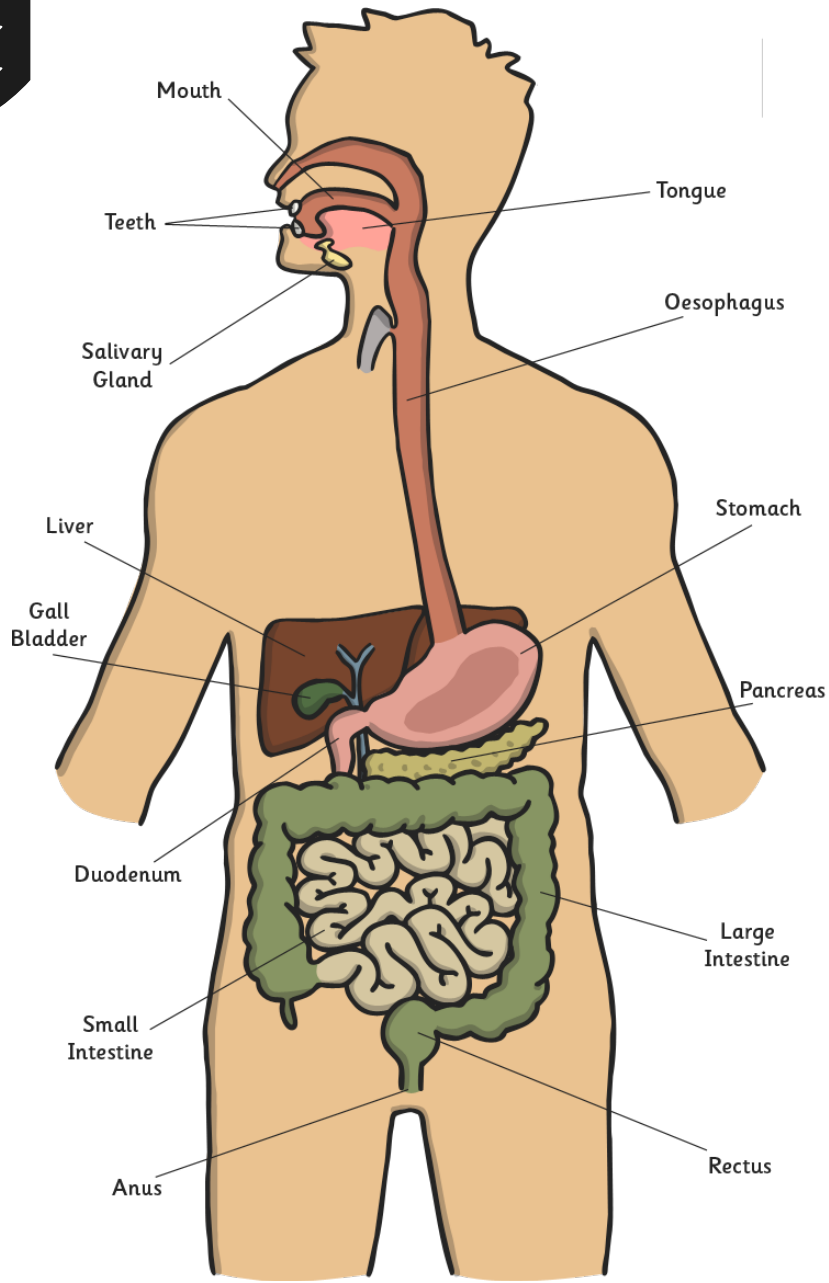

Answer the following questions:

What parts of the digestive system do all three animals have in common?

_____

What makes the cow's digestive system different to both the human and bird digestive systems?

_____

_____

Name one part of the bird's digestive system that is different to both the human and cow digestive systems:

_____

Why do you think different animals have different digestive systems? (Explain your answer by giving at least two reasons):

_____

_____

_____

_____

Comparing Digestive Systems

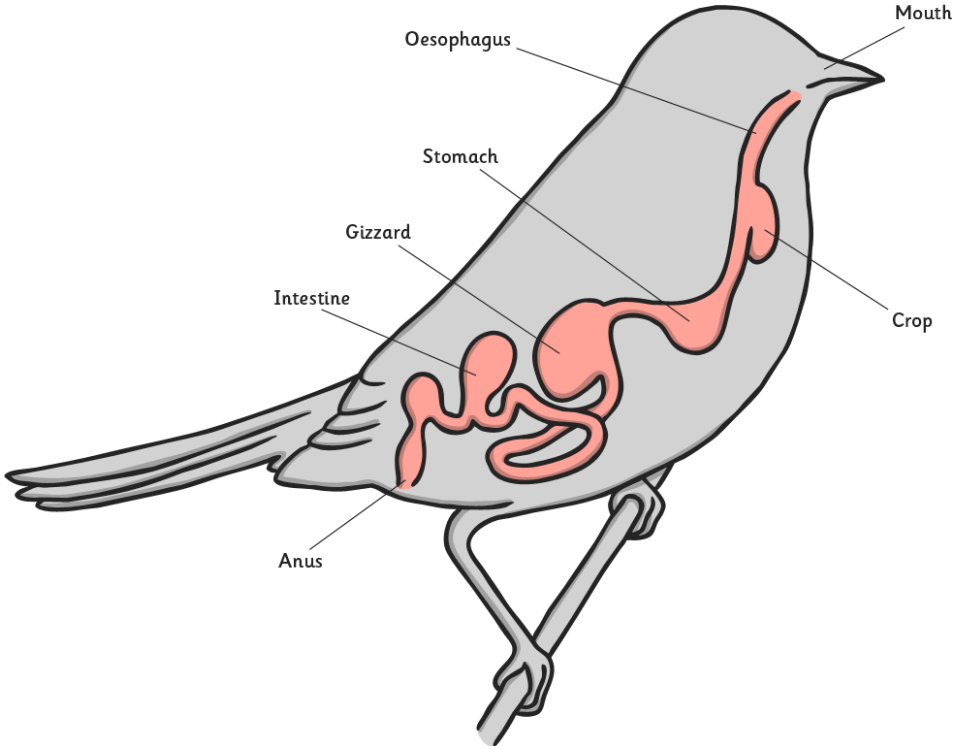

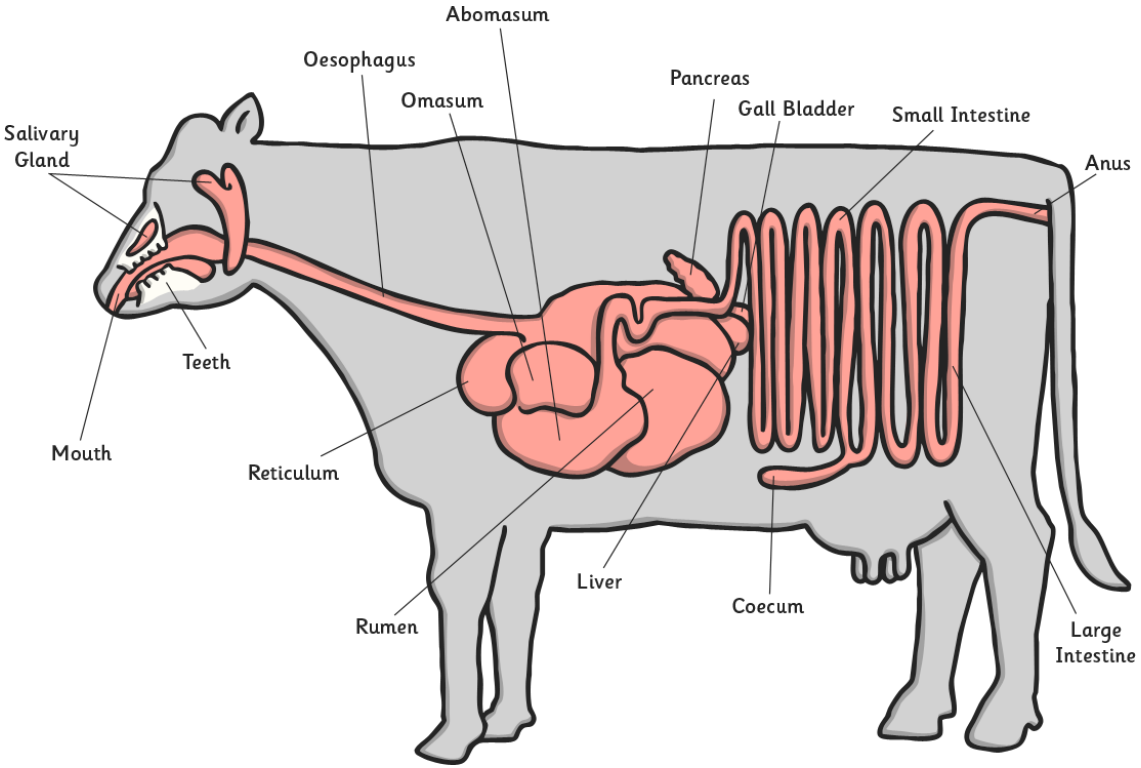

Note: The Omasum, Abomasum, Reticulum and Rumen are the names of the cow's stomachs.

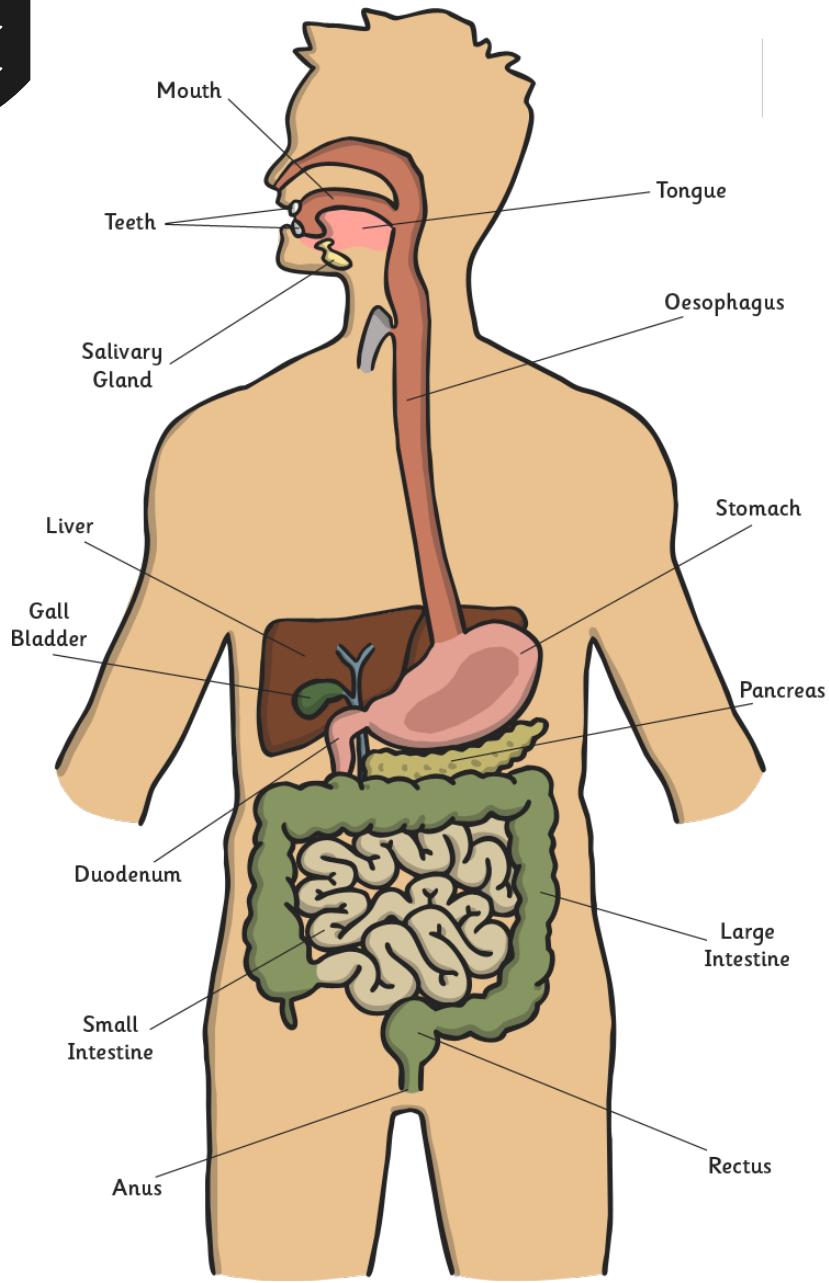

Answers

What parts of the digestive system do all three animals have in common?

Oesophagus, mouth, stomach, intestine, anus.

What makes the cow's digestive system different to both the human and bird digestive systems?

The cow\'s digestive system is different to the human and the bird digestive system because the cow has 3 stomachs.

Name one part of the bird's digestive system that is different to both the human and cow digestive systems:

The gizzard/the crop

Why do you think different animals have different digestive systems? (Explain your answer by giving at least two reasons):

Child\'s own response but could include reference to the size of the animals and the type of diet they eat.